# Dr Oliver Mathematics
# Extended Mathematics Certificate
# Sample Assessment Materials: Calculator
# 1 hour 15 minutes

The total number of marks available is 60.
You must write down all the stages in your working.

1. (a) Factorise (1)

$$x^2 - 25.$$

**Solution**

Well,

$$\left.\begin{array}{ll}\text{add to:} & 0 \\ \text{multiply to:} & -25\end{array}\right\} +5,\ -5$$

so

$$x^2 - 25 = \underline{\underline{(x+5)(x-5)}}.$$

(b) Write (3)

$$(x-3)(x+7)(x+3)(x-6)$$

in the form

$$(x^2 - d)(ax^2 + bx + c),$$

where $a$, $b$, $c$, and $d$ are integers.

**Solution**

$$(x-3)(x+7)(x+3)(x-6) = (x-3)(x+3)(x+7)(x-6)$$

Dr Oliver Mathematics

| $\times$ | $x$ | $-3$ |
|---|---|---|
| $x$ | $x^2$ | $-3x$ |
| $+3$ | $+3x$ | $-9$ |

and

| $\times$ | $x$ | $+7$ |
|---|---|---|
| $x$ | $x^2$ | $+7x$ |
| $-6$ | $-6x$ | $-42$ |

$$= \underline{\underline{(x^2 - 9)(x^2 + x - 42)}};$$

hence, $\underline{\underline{a = 1}}$, $\underline{\underline{b = 1}}$, $\underline{\underline{c = -42}}$, and $\underline{\underline{d = -9}}$.

2. $w$, $x$, $y$, and $z$ are four consecutive integers. (5)

Prove algebraically, that for any set of four consecutive integers

$$yz - wx$$

is equal to the sum of the four consecutive integers.

**Solution**

Let them be $w$, $(w + 1)$, $(w + 2)$, and $(w + 3)$, respectively. Then

$$yz - wx = (w + 2)(w + 3) - w(w + 1)$$

Dr Oliver Mathematics

| $\times$ | $w$ | $+2$ |
|---|---|---|
| $w$ | $w^2$ | $+2w$ |
| $+3$ | $+3w$ | $+6$ |

$$\begin{aligned}
&= (w^2 + 5w + 6) - (w^2 + w) \\
&= 4w + 6 \\
&= w + (w+1) + (w+2) + (w+3) \\
&= \underline{\underline{w + x + y + z}};
\end{aligned}$$

hence, $(yz - wx)$is equal to the <u>sum of the four consecutive integers</u>.

3. Triangles $ABC$ and $PQR$ are similar. (4)

Triangle $ABC$ is an isosceles triangle where

- one of the angles is $40°$,
- one of the angles is obtuse, and
- two of the sides are each 10 cm.

Length $PQ = 1.5 \times$ length $AB$.

Work out the area of triangle $PQR$.
Give your answer correct to 3 significant figures.

**Solution**

Well, *two* of the angles are $40°$ and the other is

$$180 - 2 \times 40 = 100°.$$

$$\begin{aligned}
PQ &= 1.5 \times AB \\
&= 15 \text{ cm}.
\end{aligned}$$

Dr Oliver Mathematics

Finally,

$$\begin{aligned}\text{area} &= \tfrac{1}{2}ab\sin C\\ &= \tfrac{1}{2}\times 15\times 15\times \sin 100^\circ\\ &= 110.790\,872\,2\ \text{(FCD)}\\ &= \underline{\underline{111\ \text{cm}^2\ (3\ \text{sf})}}.\end{aligned}$$

4. The graph of

$$y = ab^{-x}$$

passes through the points $(0, 0.7)$ and $(3, 0.087\,5)$

(a) Find the value of $a$ and the value of $b$. (4)

**Solution**

Well,

$$\begin{aligned}x = 0, y = 0.7 &\Rightarrow 0.7 = ab^0\\ &\Rightarrow \underline{\underline{a = 0.7}}\end{aligned}$$

and

$$\begin{aligned}x = 3, y = 0.087\,5 &\Rightarrow 0.087\,5 = 0.7\times b^{-3}\\ &\Rightarrow b^{-3} = \tfrac{1}{8}\\ &\Rightarrow b^3 = 8\\ &\Rightarrow \underline{\underline{b = 2}}.\end{aligned}$$

(b) Hence, on the grid below, sketch the graph of (2)

$$y = ab^{-x}.$$

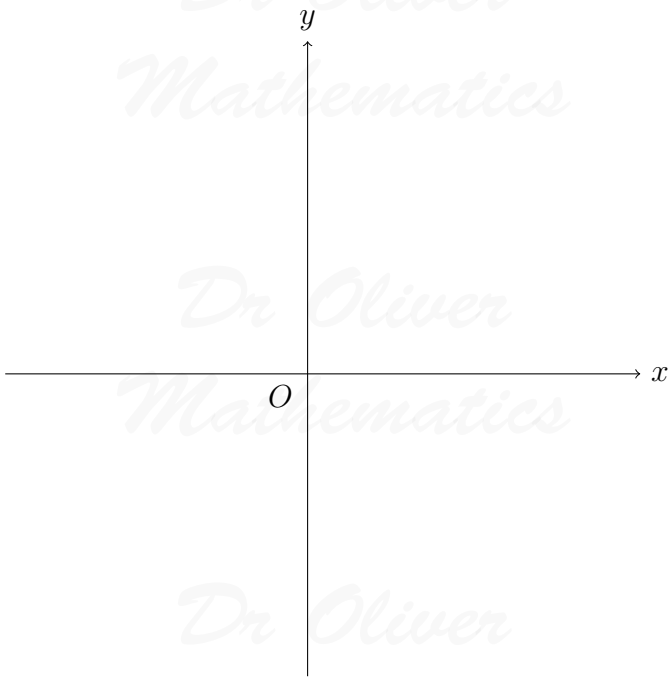


**Solution**

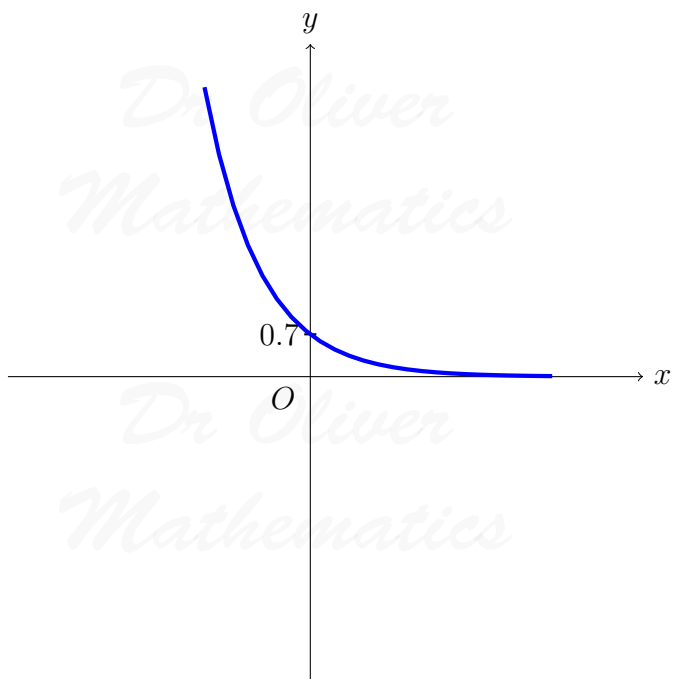


5. (a) Sketch the graph of (2)

$$y = \sin x^\circ \text{ for } -180 \leqslant x \leqslant 180.$$

Dr Oliver Mathematics

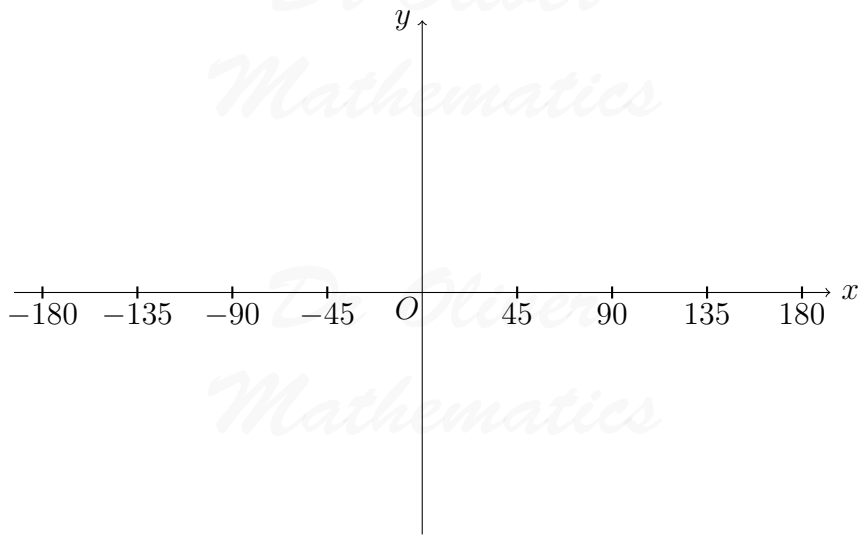


**Solution**

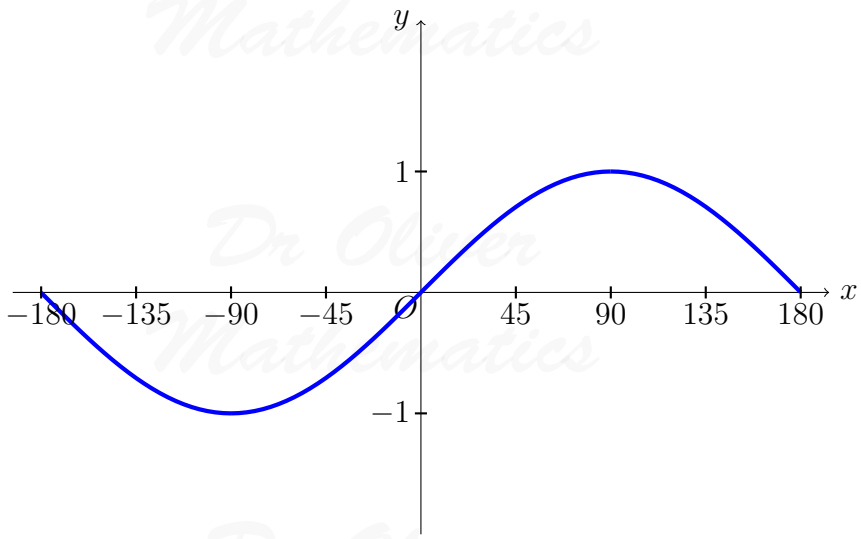


(b) Solve (2)

$$2w^2 + 3w + 1 = 0.$$

**Solution**

Well,

$$\left.\begin{array}{ll} \text{add to:} & +3 \\ \text{multiply to:} & (+2) \times (+1) = +2 \end{array}\right\} +1,\ +2$$

and so

$$\begin{aligned} 2w^2 + 3w + 1 = 0 &\Rightarrow 2w^2 + 2w + w + 1 = 0 \\ &\Rightarrow 2w(w+1) + 1(w+1) = 0 \\ &\Rightarrow (2w+1)(w+1) = 0 \\ &\Rightarrow 2w + 1 = 0 \text{ or } w + 1 = 0 \\ &\Rightarrow \underline{\underline{w = -\tfrac{1}{2} \text{ or } w = -1}}. \end{aligned}$$

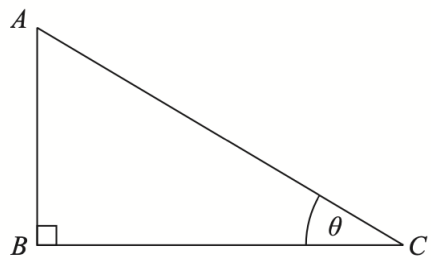

$ABC$ is a right-angled triangle.

(c) Use Pythagoras' theorem to show that (3)

$$\sin^2 \theta^\circ + \cos^2 \theta^\circ = 1.$$

**Solution**

Well,

$$\begin{aligned} \sin^2 x + \cos^2 x &= (\sin x)^2 + (\cos x)^2 \\ &= \left(\frac{AB}{AC}\right)^2 + \left(\frac{BC}{AC}\right)^2 \\ &= \frac{AB^2}{AC^2} + \frac{BC^2}{AC^2} \\ &= \frac{AB^2 + BC^2}{AC^2} \\ &= \frac{AC^2}{AC^2} \\ &= \underline{\underline{1}}, \end{aligned}$$

as required.

Given that

$$\sin^2 x^\circ + \cos^2 x^\circ = 1$$

is true for all values of $x$,

(d) solve (4)

$$3 - 2\cos^2 x^\circ + 3\sin x^\circ = 0 \text{ for } -180 \leqslant x \leqslant 180.$$

**Solution**

Now,

$$\begin{aligned} & 3 - 2\cos^2 x^\circ + 3\sin x^\circ = 0 \\ \Rightarrow\ & 3 - 2(1 - \sin^2 x^\circ) + 3\sin x^\circ = 0 \\ \Rightarrow\ & 3 - 2 + 2\sin^2 x^\circ + 3\sin x^\circ = 0 \\ \Rightarrow\ & 2\sin^2 x^\circ + 3\sin x^\circ + 1 = 0 \end{aligned}$$

$$\left.\begin{array}{ll} \text{add to:} & +3 \\ \text{multiply to:} & (+2) \times (+1) = +2 \end{array}\right\} +1,\ +2$$

e.g.,

$$\begin{aligned} \Rightarrow\ & 2\sin^2 x^\circ + 2\sin x^\circ + \sin x^\circ + 1 = 0 \\ \Rightarrow\ & 2\sin x^\circ(\sin x^\circ + 1) + 1(\sin x^\circ + 1) = 0 \\ \Rightarrow\ & (2\sin x^\circ + 1)(\sin x^\circ + 1) = 0 \\ \Rightarrow\ & 2\sin x^\circ + 1 = 0 \text{ or } \sin x^\circ + 1 = 0 \\ \Rightarrow\ & \sin x^\circ = -\tfrac{1}{2} \text{ or } \sin x^\circ = -1. \end{aligned}$$

$\underline{\sin x^\circ = -\frac{1}{2}}$ :

$$\sin x^\circ = -\tfrac{1}{2} \Rightarrow \underline{\underline{x = -150 \text{ or } x = -30}}.$$

$\underline{\sin x^\circ = -1}$ :

$$\sin x^\circ = -1 \Rightarrow \underline{\underline{x = -90}}.$$

6. (a) Use the factor theorem to show that $(x - 2)$ is a factor of (2)

$$x^3 - x^2 - 14x + 24.$$

**Solution**

Let

$$\mathrm{f}(x) = x^3 - x^2 - 14x + 24.$$

Now,

$$\begin{aligned}\mathrm{f}(2) &= 2^3 - 2^2 - 14(2) + 24\\ &= 8 - 4 - 28 + 24\\ &= 0.\end{aligned}$$

As there is no remainder, $\underline{\underline{(x-2)}}$ is a factor of the cubic.

Hence or otherwise, given that $x = 2y$,

(b) write the expression (4)

$$8y^3 - 4y^2 - 28y + 24$$

as a product of its linear factors.

**Solution**

Well,

$$\begin{aligned}8y^3 - 4y^2 - 28y + 24 &= (2y)^3 - (2y)^2 - 14(2y) + 24\\ &= x^3 - x^2 - 14x + 24.\end{aligned}$$

We use synthetic division:

$$\begin{array}{c|cccc} 2 & 1 & -1 & -14 & 24 \\ & \downarrow & 1 & 2 & -24 \\ \hline & 1 & 1 & -12 & 0 \end{array}$$

so

$$x^3 - x^2 - 14x + 24 = (x-2)(x^2 + x - 12)$$

$$\left.\begin{array}{ll}\text{add to:} & +1\\ \text{multiply to:} & -12\end{array}\right\} -3,\ +4$$

$$\begin{aligned}&= (x-2)(x-3)(x+4)\\ &= \underline{\underline{(2y-2)(2y-3)(2y+4)}}.\end{aligned}$$

7. Use the trapezium rule to find an estimate for the area of the region under the curve (4)

$$y = 2^x$$

and between $x = 1$, $x = 7$, and the $x$-axis.

Use 4 strips of equal width.
Give your answer correct to 3 significant figures.

**Solution**

Well,

$$\frac{7-1}{4} = 1.5$$

and

| $x$ | 1 | 2.5 | 4 | 5.5 | 7 |
|---|---|---|---|---|---|
| $y$ | 1 | 5.656... | 16 | 45.254... | 128 |

Now,

$$\begin{aligned}\text{area} &= \tfrac{1}{2} \times 1.5 \times [1 + (5.656\ldots + 16 + 45.254\ldots) + 1] \\ &= 197.117\,532\,4 \text{ (FCD)} \\ &= \underline{\underline{197 \text{ (3 sf)}}}.\end{aligned}$$

8.

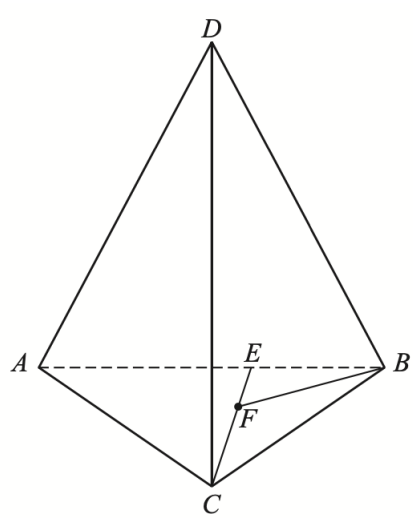

$ABCD$ is a triangular based pyramid. (6)

- $E$ is a point on the line $AB$.
- $F$ is a point on the line $CE$, such that $CF : FE = 3 : 2$.
- $BC = 7.2$ cm.
- $BF = 4.1$ cm.
- Angle $CBF = 49°$.
- Angle $CED = 109°$.
- Angle $CDE = 32°$.

Find the length of $CD$.
Give your answer correct to 3 significant figures.

**Solution**

Cosine rule:

$$\begin{aligned} & CF^2 = BC^2 + BF^2 - 2 \times BC \times BF \times \cos CBF \\ \Rightarrow\ & CF^2 = 7.2^2 + 4.1^2 - 2 \times 7.2 \times 4.1 \times \cos 49° \\ \Rightarrow\ & CF^2 = 29.916\,274\,93 \text{ (FCD)} \\ \Rightarrow\ & CF = 5.469\,577\,217 \text{ (FCD)}. \end{aligned}$$

Now,

$$\begin{aligned} CE &= \frac{(3+2)}{3} \times CF \\ &= \tfrac{5}{3} \times 5.469\ldots \\ &= 9.115\,962\,028 \text{ (FCD)}. \end{aligned}$$

Finally, the sine rule:

$$\begin{aligned} \frac{CD}{\sin CED} = \frac{CE}{\sin CDE} &\Rightarrow \frac{CD}{\sin 109°} = \frac{9.115\ldots}{\sin 32°} \\ &\Rightarrow CD = \frac{9.115\ldots \sin 109°}{\sin 32°} \\ &\Rightarrow CD = 16.265\,329\,48 \text{ (FCD)} \\ &\Rightarrow \underline{\underline{CD = 16.3 \text{ cm (3 sf)}}}. \end{aligned}$$

9. Savio is buying base cupboards for a catering kitchen.

   The cupboards come in two sizes, 600 mm wide and 900 mm wide.

Let $x$ be the number of 600 mm cupboards and $y$ be the number of 900 mm cupboards.

Two constraints are $x > 2$ and $0 < y \leqslant 9$.

(a) Explain in context what (2)

$$0 < y \leqslant 9$$

represents.

**Solution**
E.g., the number of 900 mm cupboards is greater than 0 and is less than 10.

A 600 mm cupboard costs £210.
A 900 mm cupboard costs £240.

Savio has a maximum budget of £3 600.

The total width of all the cupboards is 12 m or less.

(b) Use this information to show that (4)

$$7x + 8y \leqslant 120$$
$$2x + 3y \leqslant 40.$$

**Solution**
Now,

$$210 \times x + 240 \times y \leqslant 3\,600 \Rightarrow 210x + 240y \leqslant 3\,600$$

divide by 30:

$$\Rightarrow \underline{\underline{7x + 8y \leqslant 120}}.$$

Next,

$$12 \text{ m} \Rightarrow 1\,200 \text{ cm}$$
$$\Rightarrow 12\,000 \text{ mm}$$

and

$$600 \times x + 900 \times y \leqslant 12\,000 \Rightarrow 600x + 900y \leqslant 12\,000$$

divide by 300:

$$\Rightarrow \underline{\underline{2x + 3y \leqslant 40}}.$$

(c)

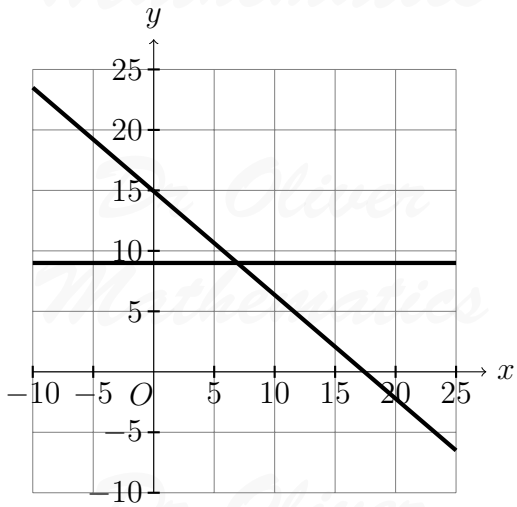

Draw a line on the grid and identify the feasible region. (1)
Label the feasible region **R**.

**Solution**

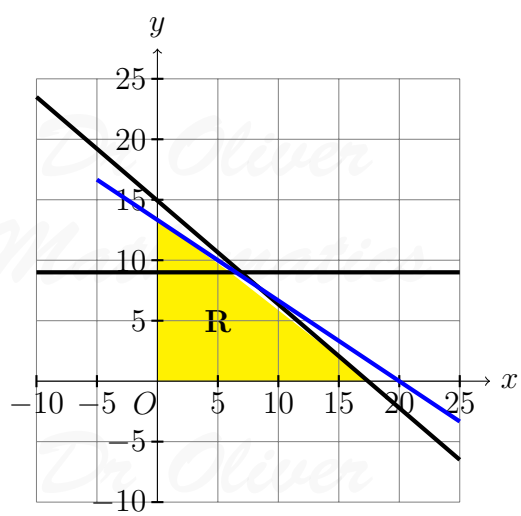

Well, the diagonal line represents

$$\begin{aligned} 7x + 8y \leqslant 120 &\Rightarrow 8y \leqslant -7x + 120 \\ &\Rightarrow y \leqslant -\tfrac{7}{8}x + 15. \end{aligned}$$

So

$$\begin{aligned} 2x + 3y \leqslant 40 &\Rightarrow 3y \leqslant -2x + 40 \\ &\Rightarrow y \leqslant -\tfrac{2}{3}x + \tfrac{40}{3}. \end{aligned}$$

Savio decides to buy 7 of the 600 mm cupboards and the maximum number of 900 mm cupboards possible.

(d) Work out the total amount of money Savio will spend buying these cupboards. (2)

**Solution**

Well,

$$\begin{aligned} x = 7 &\Rightarrow y \leqslant -\tfrac{7}{8}(7) + 15 \\ &\Rightarrow y \leqslant 8\tfrac{7}{8} \end{aligned}$$

and

$$\begin{aligned} x = 7 &\Rightarrow y \leqslant -\tfrac{2}{3}(7) + \tfrac{40}{3} \\ &\Rightarrow y \leqslant 8\tfrac{2}{3}; \end{aligned}$$

so, $y = 8$.

He will spend

$$7 \times 210 + 8 \times 240 = \underline{\underline{£3\,390}}.$$

10. A bag contains only red counters and yellow counters. (5)
There are more yellow counters than red counters.

A counter is taken at random from the bag, the colour noted, and then the counter is put back into the bag.
This process is repeated one more time.

The probability that exactly one of the two counters taken from the bag was red is 0.255.

Simon then takes one counter from the bag.

Find the probability that Simon takes a yellow counter from the bag.

**Solution**

Let $x$ be the probability that one of the yellow is chosen. Then

$$\mathrm{P}(Y) = x \text{ and } \mathrm{P}(R) = 1 - x.$$

Dr Oliver Mathematics

Now, the events are independent (why?) and so

$$\begin{aligned}
\text{P(exactly one of the two counters)} = 0.255 &\Rightarrow \mathrm{P}(R, Y) + \mathrm{P}(Y, R) = 0.255 \\
&\Rightarrow 2\,\mathrm{P}(R)\,\mathrm{P}(Y) = 0.255 \\
&\Rightarrow x(1-x) = \tfrac{51}{400} \\
&\Rightarrow 400x(1-x) = 51 \\
&\Rightarrow 400x - 400x^2 = 51 \\
&\Rightarrow 400x^2 - 400x + 51 = 0
\end{aligned}$$

$$\left.\begin{array}{ll} \text{add to:} & -400 \\ \text{multiply to:} & (+400) \times (+51) = +20\,400 \end{array}\right\} -340,\ -60$$

e.g.,

$$\begin{aligned}
&\Rightarrow 400x^2 - 340x - 60x + 51 = 0 \\
&\Rightarrow 20x(20x - 17) - 3(20x - 17) = 0 \\
&\Rightarrow (20x - 3)(20x - 17) = 0 \\
&\Rightarrow 20x - 3 = 0 \text{ or } 20x - 17 = 0 \\
&\Rightarrow x = 0.15 \text{ or } x = 0.85.
\end{aligned}$$

Hence, as there are more yellow counters than red counters, $\underline{\underline{x = 0.85}}$.

Dr Oliver Mathematics